Name: _____ Date: _____

Chapter

10 ADDITIONAL PRACTICE SUBTRACTION

Exercise 10A Subtraction Stories (1)

1. Tell a subtraction story.
Write the numbers.

(a)

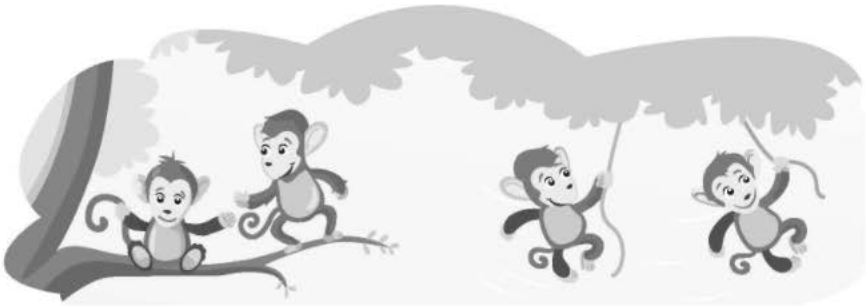

There are _____ in all.

_____ swing away.

_____ are left.

(b)

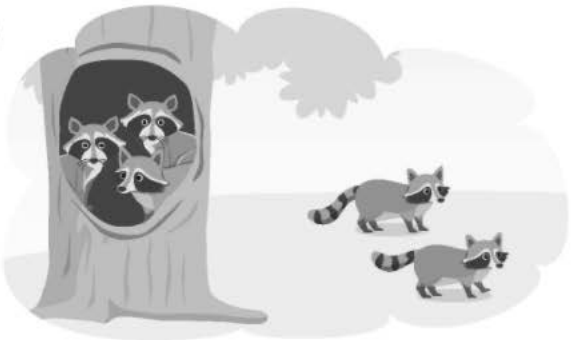

There are _____ in all.

_____ walk away.

_____ are left.

© 2022 Marshall Cavendish Education Pte Ltd

(c)

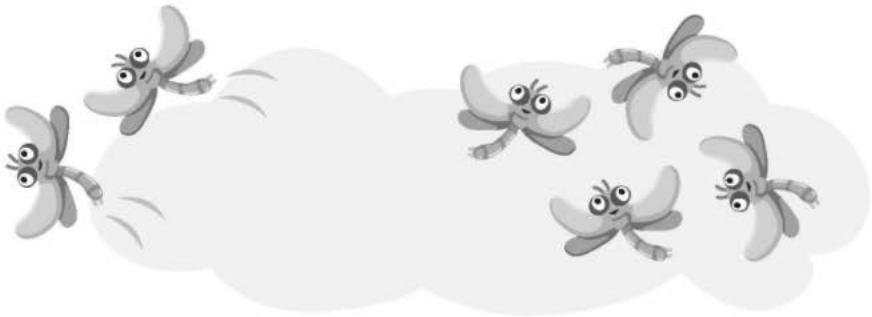

There are _____ 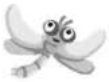 in all.

_____ 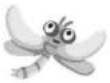 fly away.

_____ 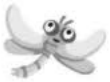 are left.

(d)

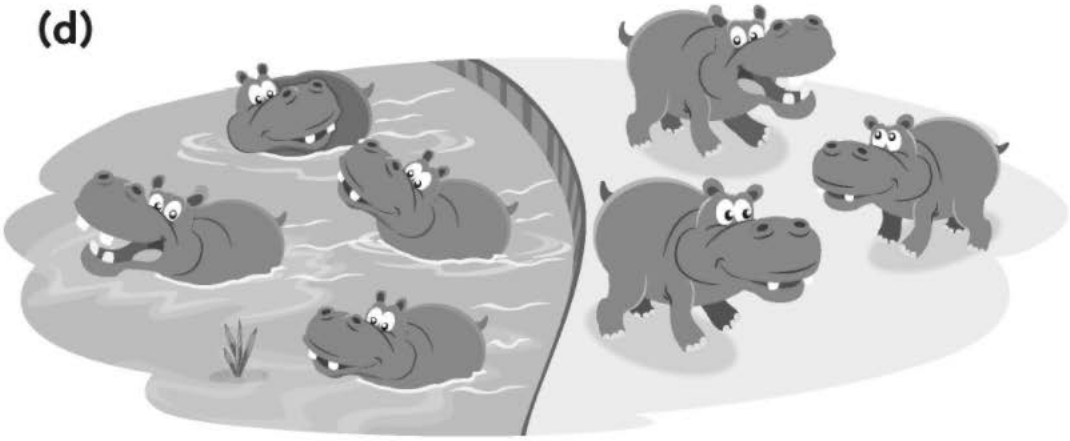

There are _____ 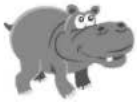 in all.

_____ 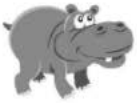 swim away.

_____ 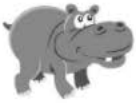 are left.

© 2022 Marshall Cavendish Education Pte Ltd

2.

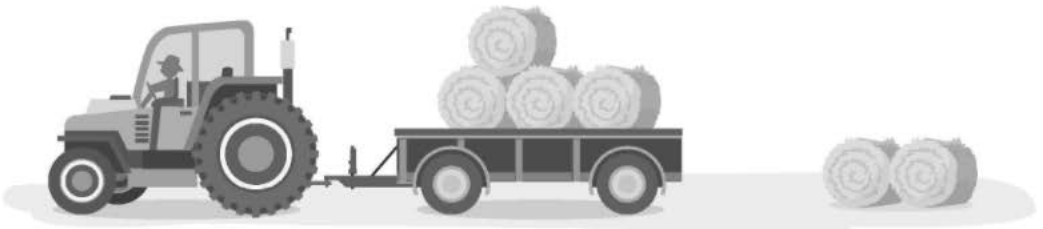

Tell a subtraction story.
Write the numbers.

6 take away _____ is _____.

There are _____ 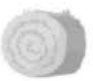 left.

3.

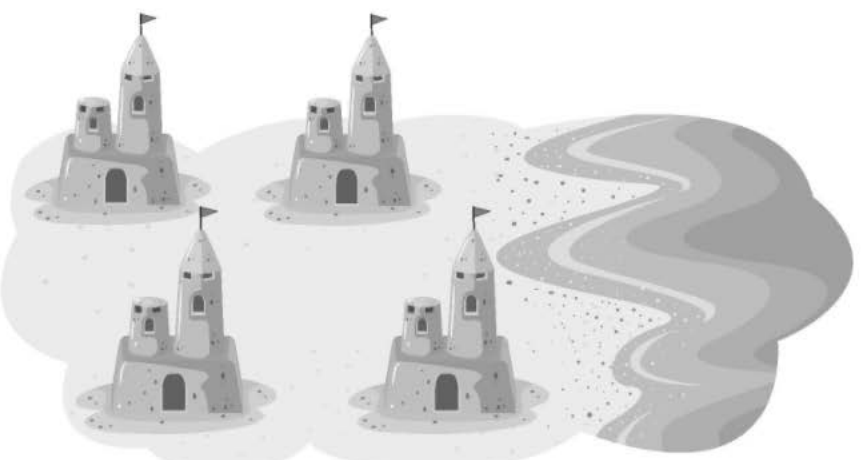

✗ to take away.
Write the numbers.

4 take away _____ is _____.

There is/are _____ 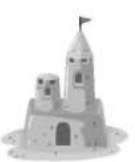 left.

© 2022 Marshall Cavendish Education Pte Ltd

Name: _____ Date: _____

Exercise 12A Count (2)

1. Circle groups of 10.
Color the correct boxes.

(a)

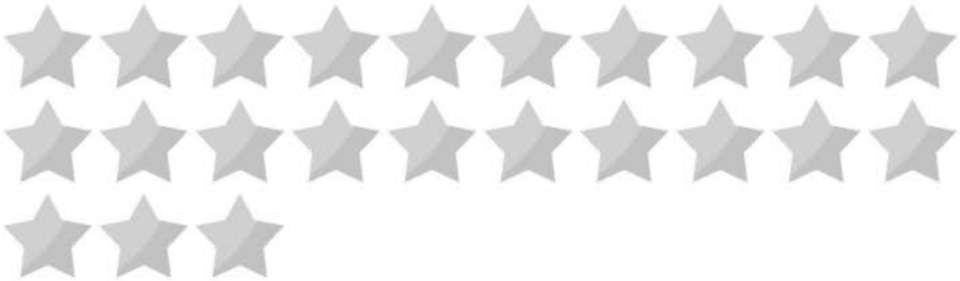

21	22	23

(b)

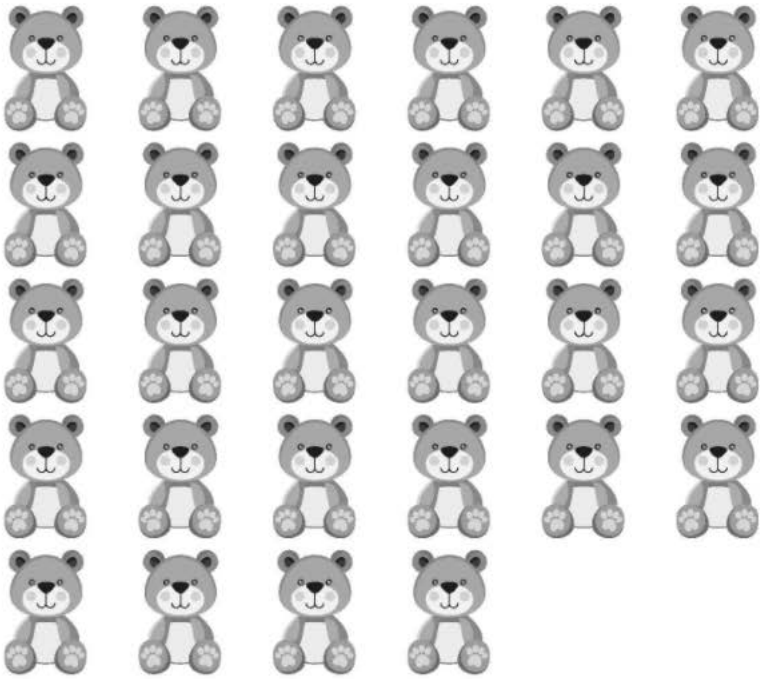

27	28	29

© 2022 Marshall Cavendish Education Pte Ltd

(c)

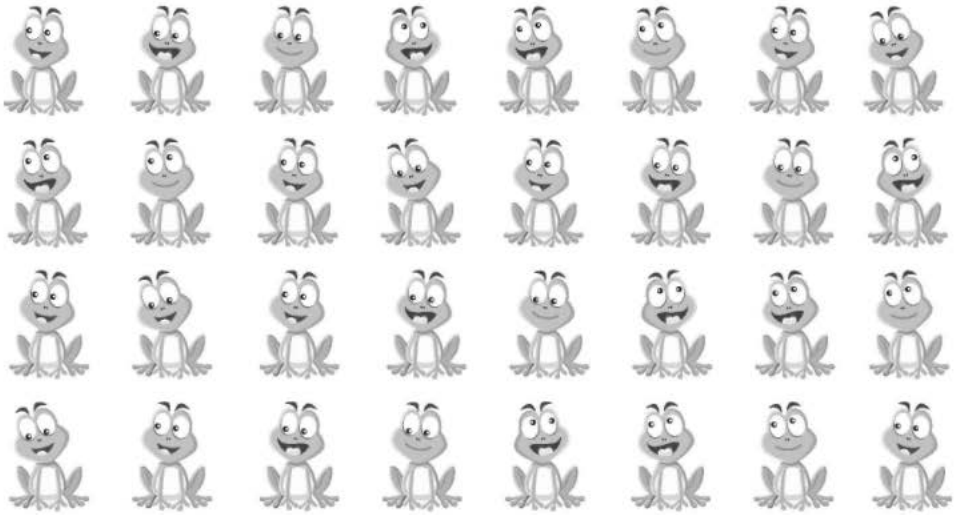

32	33	34

(d)

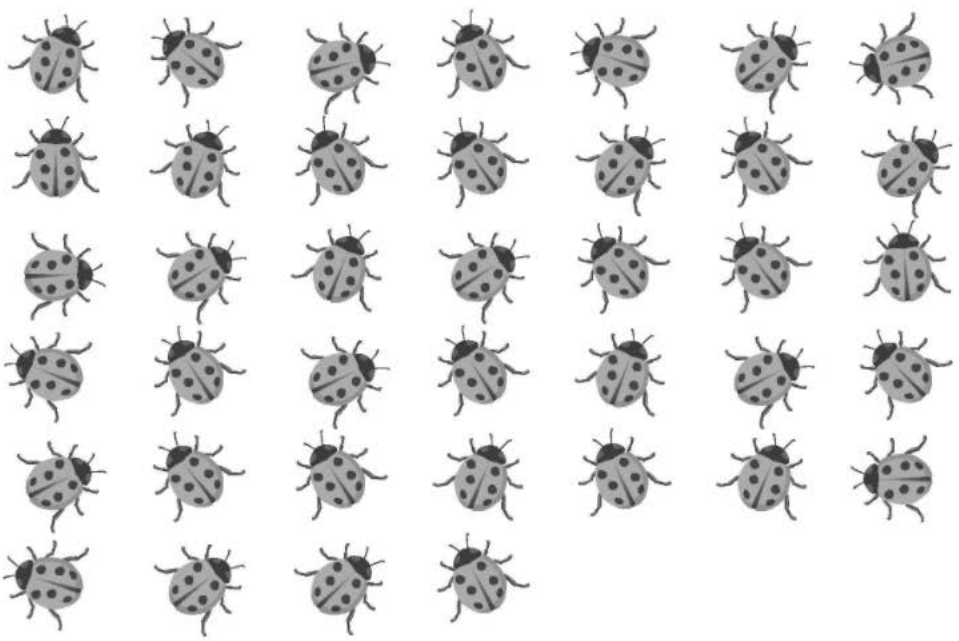

37	38	39

© 2022 Marshall Cavendish Education Pte Ltd

2. Color your favorite number.

Draw more 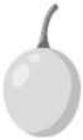 to show the number.

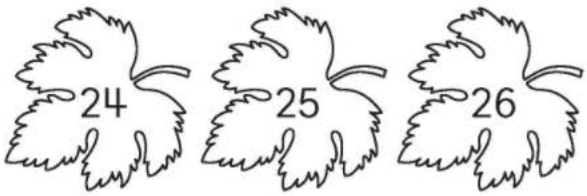

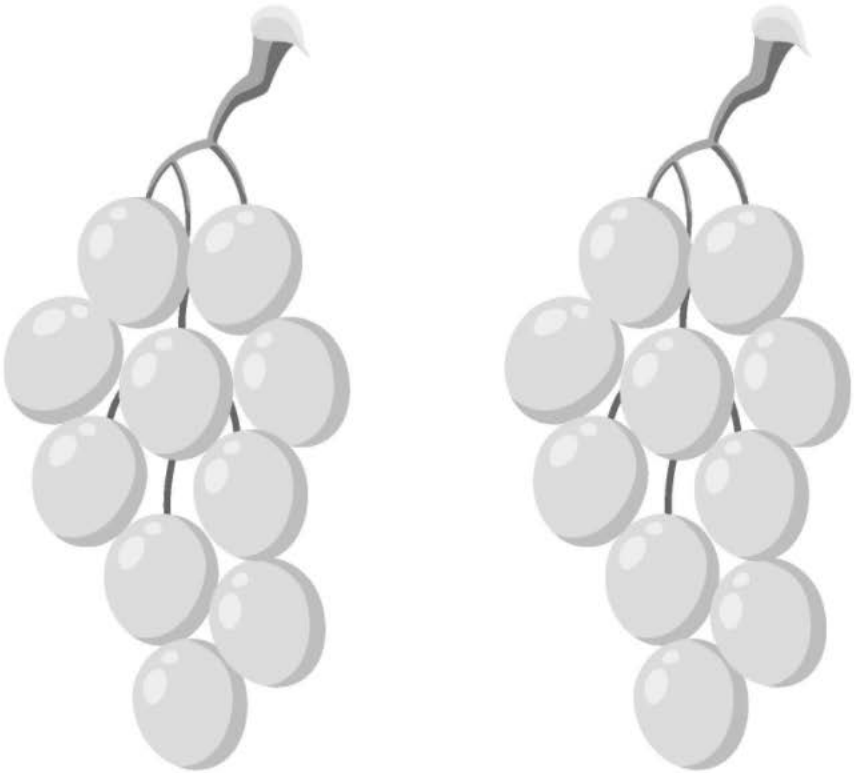

© 2022 Marshall Cavendish Education Pte Ltd