LESSON PRACTICE

Add the money. The first one is done for you.

1. $\begin{array}{r} {\scriptstyle 1\ 1} \\ \$3.2\ 1 \\ +\ \ 4.9\ 9 \\ \hline \$8.2\ 0 \end{array}$

2. $\begin{array}{r} \$7.0\ 9 \\ +\ 1.9\ 2 \\ \hline \end{array}$

3. $\begin{array}{r} \$3.3\ 3 \\ +\ 1.4\ 4 \\ \hline \end{array}$

4. $\begin{array}{r} \$6.5\ 0 \\ +\ 2.7\ 7 \\ \hline \end{array}$

5. $\begin{array}{r} \$4.0\ 0 \\ +\ 2.5\ 1 \\ \hline \end{array}$

6. $\begin{array}{r} \$5.1\ 9 \\ +\ 1.3\ 8 \\ \hline \end{array}$

7. $\begin{array}{r} \$1.0\ 0 \\ +\ \ .7\ 5 \\ \hline \end{array}$

8. $\begin{array}{r} \$2.0\ 3 \\ +\ 1.9\ 0 \\ \hline \end{array}$

9. $8.7 5
   + .8 0

10. Rose went shopping. If she spent $5.25 in one store and $3.38 in another store, how much did she spend in all?

    _____

11. Chance had $2.63 in his pocket. He got $5.50 in a birthday card. How much money does he have now?

    _____

12. Joseph bought toys for his pug dog, Max. If he spent $2.99 for a rubber bone and $3.61 for a ball, how much did he spend in all?

    _____

LESSON PRACTICE

Add the money.

1. $7.65
   + .60

2. $6.31
   + 1.29

3. $5.83
   + .24

4. $3.19
   + .90

5. $2.00
   + .98

6. $1.03
   + 1.25

7. $3.72
   + 4.08

8. $1.99
   + 1.82

9. $2.8 7
+ 6.8 9

10. Elizabeth found $3.45 in her drawer and $1.99 behind her dresser. How much money did she find in all?

_____

11. Meredith wants to buy a book that costs $5.55 and a box of crayons that costs $2.15. How much money does she need?

_____

12. Daniel's brother gave him $6.34. His sister gave him $2.95. How much money was Daniel given altogether?

_____

LESSON PRACTICE

Add the money.

1. $2.13
   + 1.92

2. $4.71
   + 1.36

3. $6.41
   + .39

4. $5.00
   + 2.50

5. $6.63
   + 2.44

6. $7.35
   + 1.05

7. $1.63
   + .72

8. $4.99
   + 3.79

9. $6.3 3
+ 2.9 1

10. Caleb lost $5.10 yesterday and $3.91 today. How much did he lose altogether?

_____

11. Caleb found $2.50 of his lost money (see #10). Timothy felt sorry for him and gave him $4.50. How much money does Caleb have now?

_____

12. Thomas has $3.72 in his left pocket and $3.68 in his right pocket. How much money does he have? Does he have enough to buy a toy that costs $6.00?

_____

Add. Regroup if needed.

1. $1.66
+ 4.08

2. $3.09
+ 2.56

3. $3.57
+ 2.62

4. 422
+ 389

5. 19
+ 16

6. 17
+ 25

These subtraction facts review subtracting 9.

7. 12
− 9

8. 18
− 9

9. 9
− 9

10. 14
− 9

11. 17
− 9

12. 13
− 9

13. $\begin{array}{r} 16 \\ -\ 9 \\ \hline \end{array}$

14. $\begin{array}{r} 15 \\ -\ 9 \\ \hline \end{array}$

Fill in the blanks and say the amount.

15.

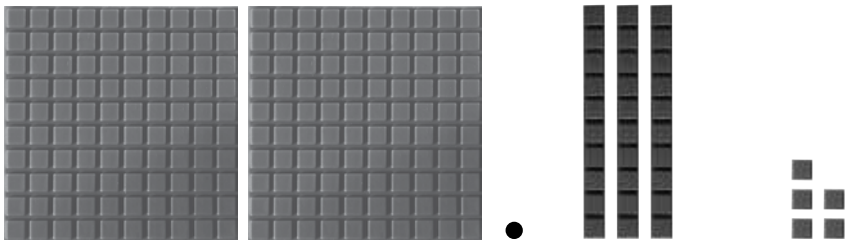

$_____ . _____ _____

16. Nicholas wrapped 9 Christmas gifts. Two gifts are left to wrap. How many gifts did he have to start with? Solve for G.
G – 9 = 2 gifts

_____

17. Forty-six grown-ups and sixty-three children are coming to the wedding. Estimate how many chairs are needed, and then add to find the exact number.

_____

18. Jacob spent $2.78 for a sandwich and $1.19 for a drink. How much did he spend in all?

_____

Add. Regroup if needed.

1. $1.68
+ 4.77

2. $4.56
+ 4.44

3. $2.63
+ .51

4. 684
+ 122

5. 62
+ 29

6. 83
+ 7

These subtraction facts review subtracting 8.

7. 11
− 8

8. 9
− 8

9. 17
− 8

10. 12
− 8

11. 14
− 8

12. 13
− 8

13. $\begin{array}{r} 15 \\ -\ 8 \\ \hline \end{array}$

14. $\begin{array}{r} 16 \\ -\ 8 \\ \hline \end{array}$

Fill in the blanks and say the amount.

15.

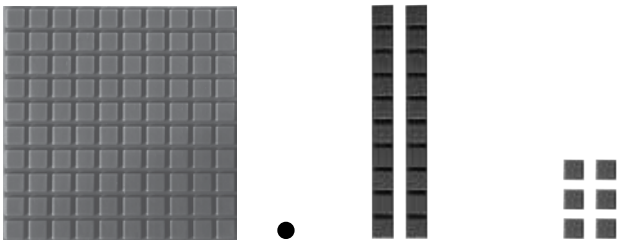

$_____ . _____ _____

16. Emily lost 8 dimes. If she has 5 dimes left, how many did she have to start with? Solve for the unknown. Set this up like #16 on 12D.

_____

17. Ava wrapped 267 candies with nuts and 197 plain candies to sell in her dad's shop. How many candies did she wrap in all? Round to hundreds and estimate, and then solve.

_____

18. Michael has 3 dimes and 5 nickels. Find out how much money he has in all. Use a dollar sign and decimal point when writing your answer.

_____

Add. Regroup if needed.

1. $2.78
+ 6.58

2. $3.52
+ 1.77

3. $8.91
+ .05

4. 379
+ 264

5. 54
+ 18

6. 47
+ 9

These subtraction facts review subtracting 8 and doubles.

7. 12
− 6

8. 13
− 8

9. 10
− 5

10. 14
− 7

11. 12
− 8

12. 17
− 8

13. $\begin{array}{r} 8 \\ -\ 4 \\ \hline \end{array}$

14. $\begin{array}{r} 6 \\ -\ 3 \\ \hline \end{array}$

Fill in the blanks and say the amount.

15.

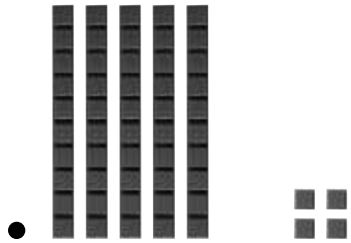

$____ . _____ _____

16. I watched 8 birds fly away from my bird feeder. If 8 birds are left on the feeder, how many were there to start with? Solve for the unknown.

_____

17. Bria has three nickels and five pennies. How much money does she have in all? Use a dollar sign and decimal point when writing your answer.

_____

18. Kara talked on the phone 35 minutes yesterday and 17 minutes today. How many minutes did she talk in all?

_____

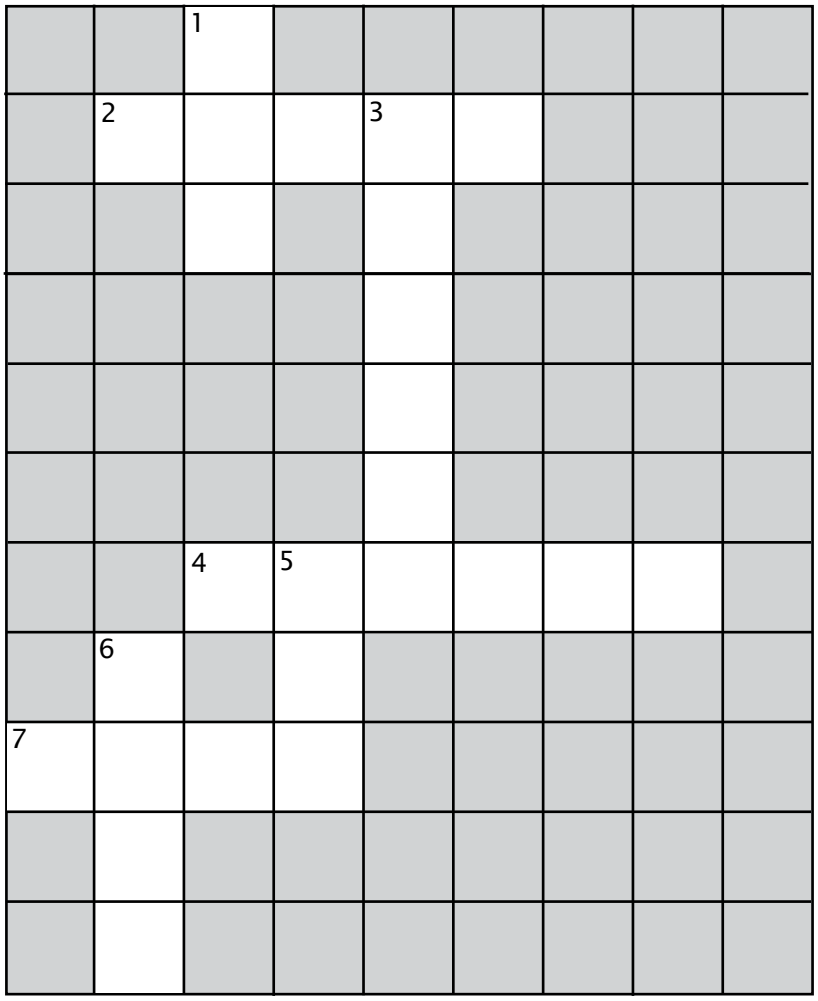

Answer the questions and fill in the crossword puzzle.

Across

2. The coin worth one cent is a _____ .

4. A _____ is worth one hundred cents.

7. The coin worth ten cents is a _____ .

Down

1. How many cents are in a dime? _____

3. The coin worth five cents is a _____.

5. How many cents in a penny? _____

6. How many cents in a nickel? _____

Draw pictures to help you review subtraction facts. Cross out the pictures you subtract each time.

1. Jim blew 18 soap bubbles. Draw the bubbles.

2. Jeff popped nine bubbles. How many bubbles are left? _____

3. The cat broke three bubbles. How many bubbles are left? _____

4. Four bubbles landed on the table and broke. How many bubbles are left? _____

5. Two bubbles floated out the door and disappeared. Now how many bubbles are left? _____

Write using place value notation.

1. 628 = _____ + _____ + _____

2. 49 = _____ + _____

Add using place value notation.

3.
$$\begin{array}{r} 16 \\ +32 \\ \hline \end{array} \rightarrow \begin{array}{r} 10+6 \\ 30+2 \\ \hline \end{array}$$

4.
$$\begin{array}{r} 380 \\ +516 \\ \hline \end{array} \rightarrow \begin{array}{r} 300+80+0 \\ 500+10+6 \\ \hline \end{array}$$

5.
$$\begin{array}{r} 54 \\ +22 \\ \hline \end{array} \rightarrow \begin{array}{r} 50+4 \\ 20+2 \\ \hline \end{array}$$

6.
$$\begin{array}{r} 433 \\ +425 \\ \hline \end{array} \rightarrow \begin{array}{r} 400+30+3 \\ 400+20+5 \\ \hline \end{array}$$

Round to the nearest ten and estimate. Then find the exact answer.

7. $\begin{array}{r} 34 \\ +\ 61 \\ \hline \end{array}$ ( ) ( ) ( )

8. $\begin{array}{r} 12 \\ +\ 16 \\ \hline \end{array}$ ( ) ( ) ( )

Compare, and then fill in the oval with <, >, or =.

9. 4 + 6 ◯ 6 + 4

10. 49 ◯ 94

Solve for the unknown.

11. 7 + X = 14

12. 5 + Y = 8

13. 8 + A = 16

14. I saw 45 deer and 12 moose in the park. How many large animals did I see?

_____

15. Riley saved 132 pennies and 160 nickels. How many coins has she saved?

_____