Name: _____ Date: _____

Chapter

5 ADDITIONAL PRACTICE LENGTH

Exercise 5A Measure and Estimate Length in Metric Units (1)

1. Fill in the blanks with **more** or **less**.

(a)

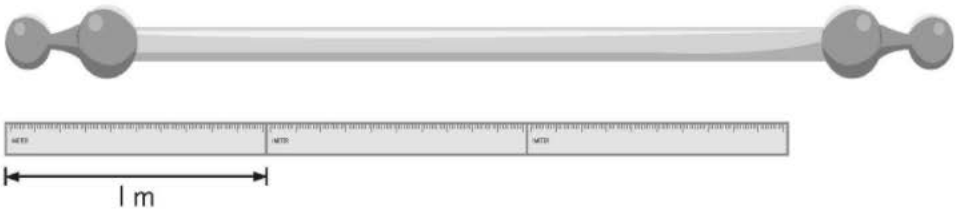

The length of the curtain rod is _____ than 3 meters.

(b)

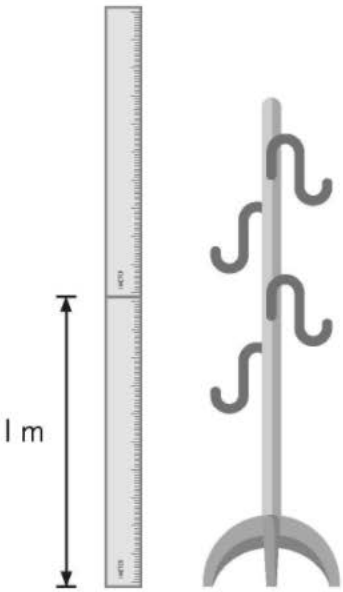

The height of the coat stand is _____ than 2 meters.

© 2022 Marshall Cavendish Education Pte Ltd

2. Fill in the blanks.

(a)

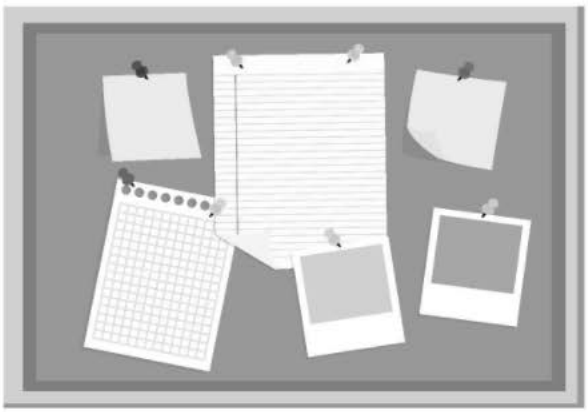

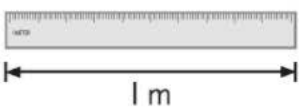

The bulletin board is about _____ meters long.

(b)

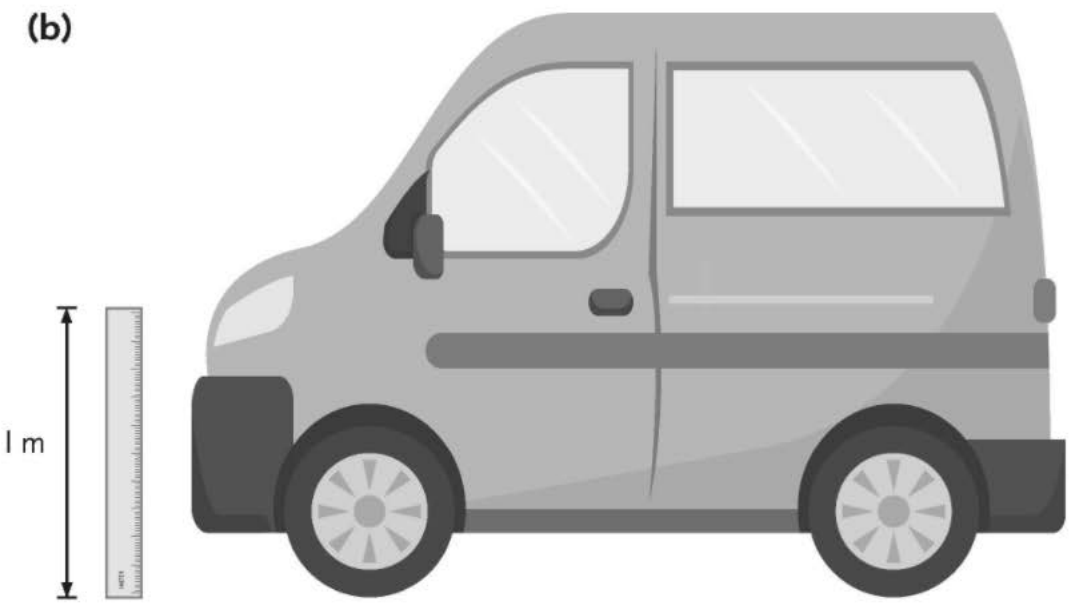

The van is about _____ meters tall.

© 2022 Marshall Cavendish Education Pte Ltd

(c)

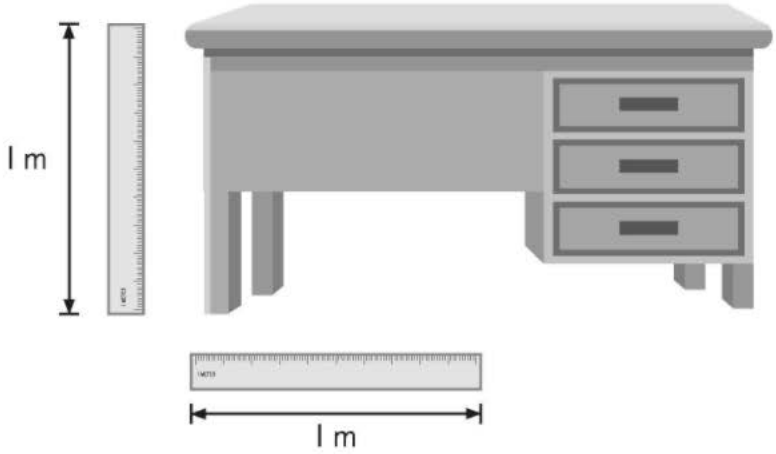

The desk is about _____ meter tall.

The desk is about _____ meters long.

(d)

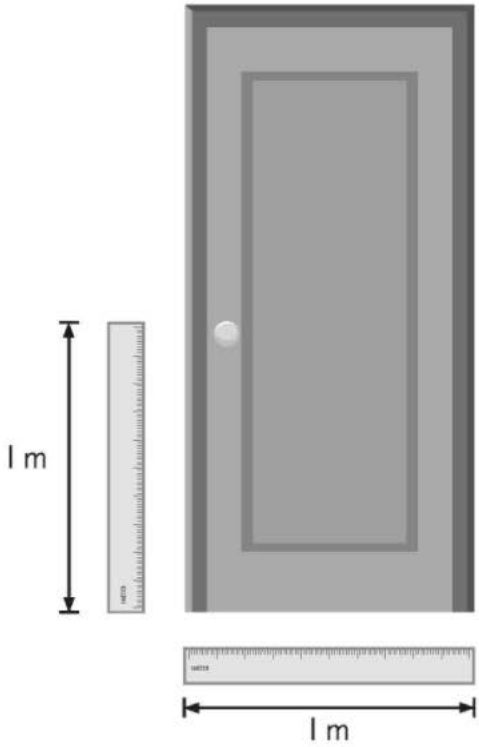

The width of the door is about _____ meter.

The height of the door is about _____ meters.

© 2022 Marshall Cavendish Education Pte Ltd

Name: _____ Date: _____

Exercise 5B Measure and Estimate Length in Customary Units (3)

1. Fill in the blanks.

(a)

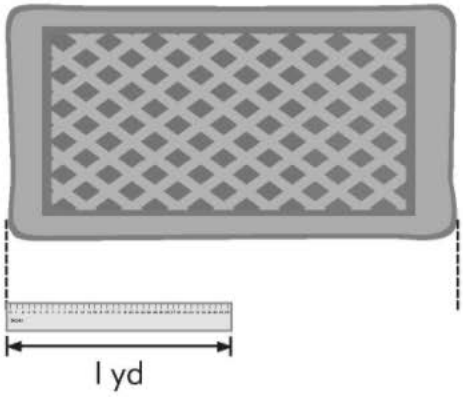

The length of the blanket is about _____ yards.

(b)

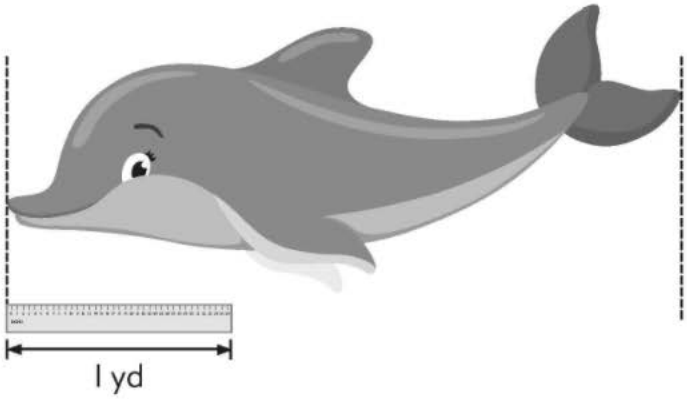

The baby dolphin is about _____ yards long.

© 2022 Marshall Cavendish Education Pte Ltd

(c)

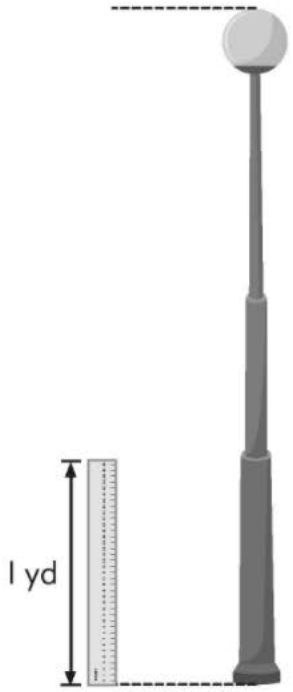

The lamppost is about _____ yards tall.

(d)

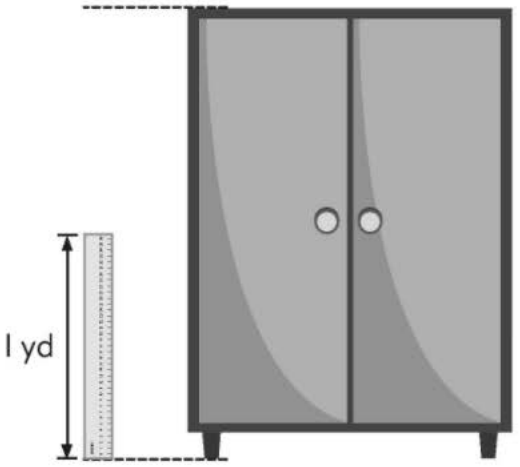

The height of the cupboard is about _____ yards.

© 2022 Marshall Cavendish Education Pte Ltd

2. Write **feet** or **yards**.

(a)

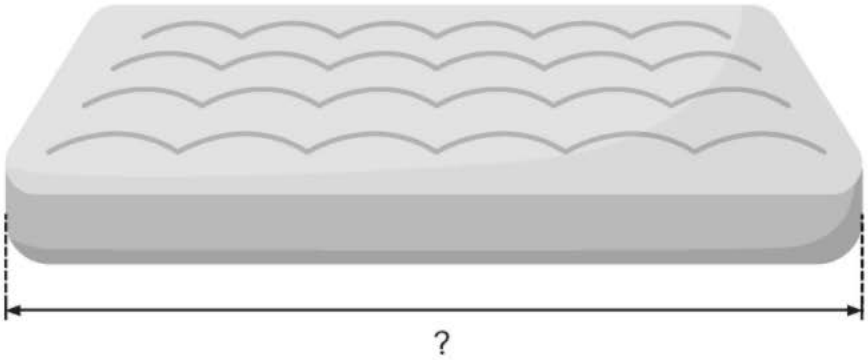

The length of the mattress is about 6 _____.

(b)

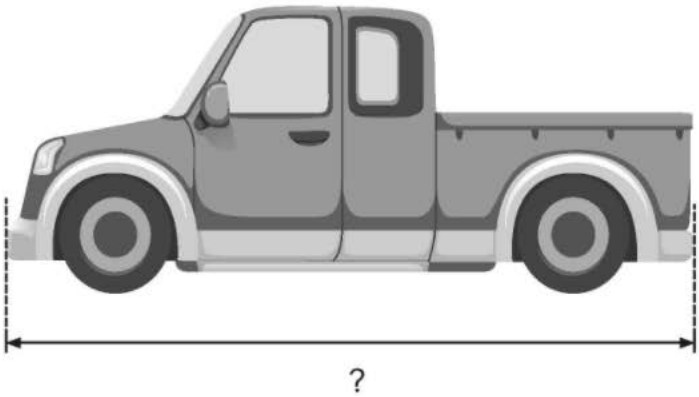

The length of the truck is about 4 _____.

© 2022 Marshall Cavendish Education Pte Ltd